# Exercises I.

www.simbola.org

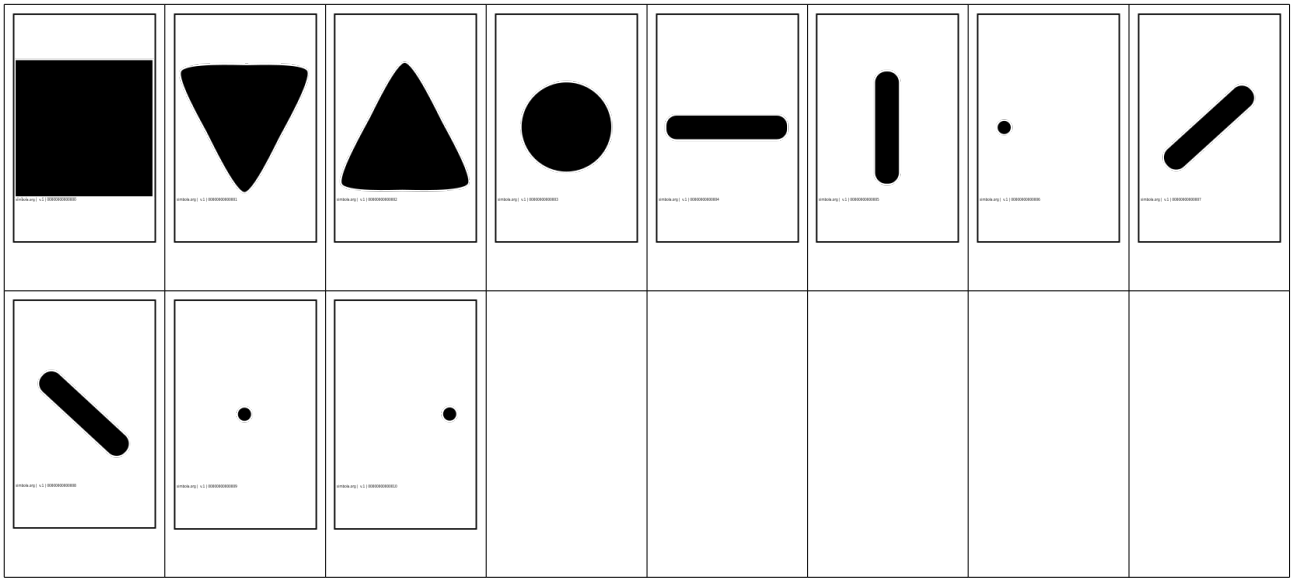

Simbola V1 contains 11 different shapes. [00] [01] … [10]

1. Draw all combinations of shapes for two layers:


(CC-by-sa-3.0) creativecommons.org/licenses/by-sa/3.0/legalcode

# Exercises I.

www.simbola.org

# Exercises I.

www.simbola.org

Draw all variations of valid shape positions (different layers) and write the notation (like space[xxyyzz….] under each drawing:

| | | | | | | | |
|---|---|---|---|---|---|---|---|
| 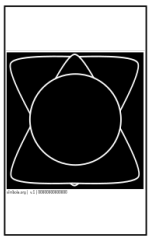 | | | | | | | |
| | | | | | | | |
| | | | | | | | |
| | | | | | | | |

# Exercises I.

www.simbola.org

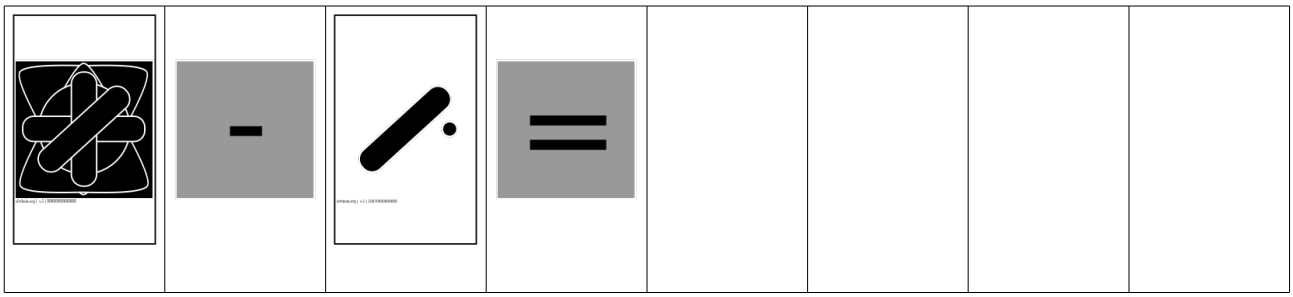

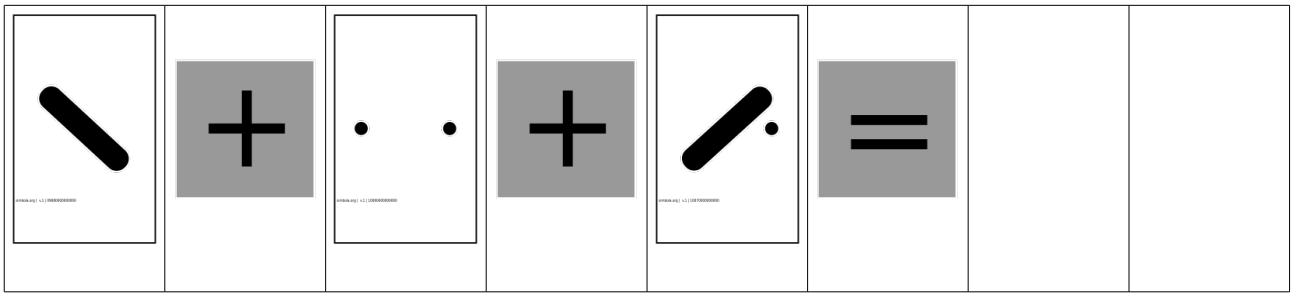

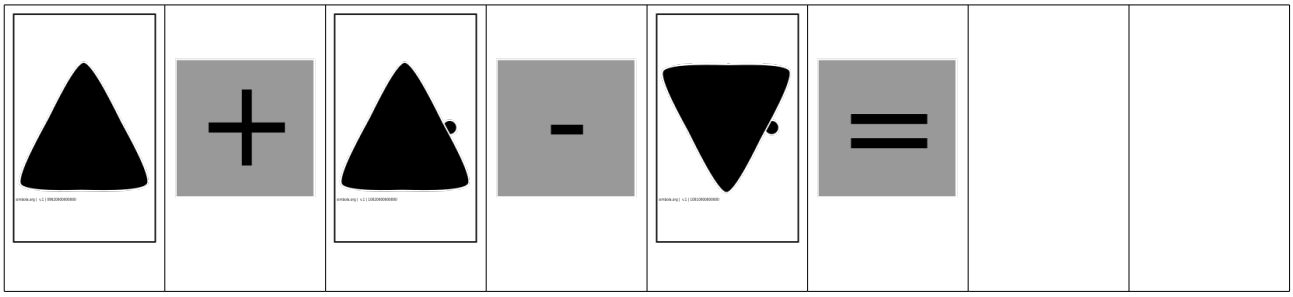

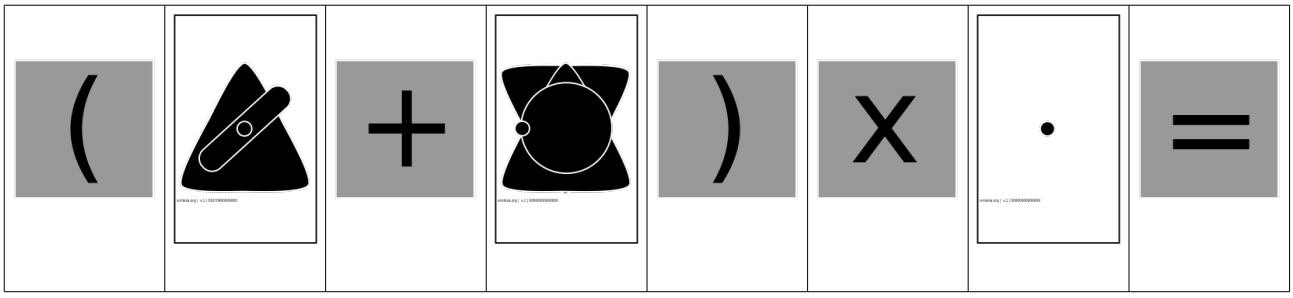

Calculate and draw the results for each operation:

# Exercises I.

www.simbola.org

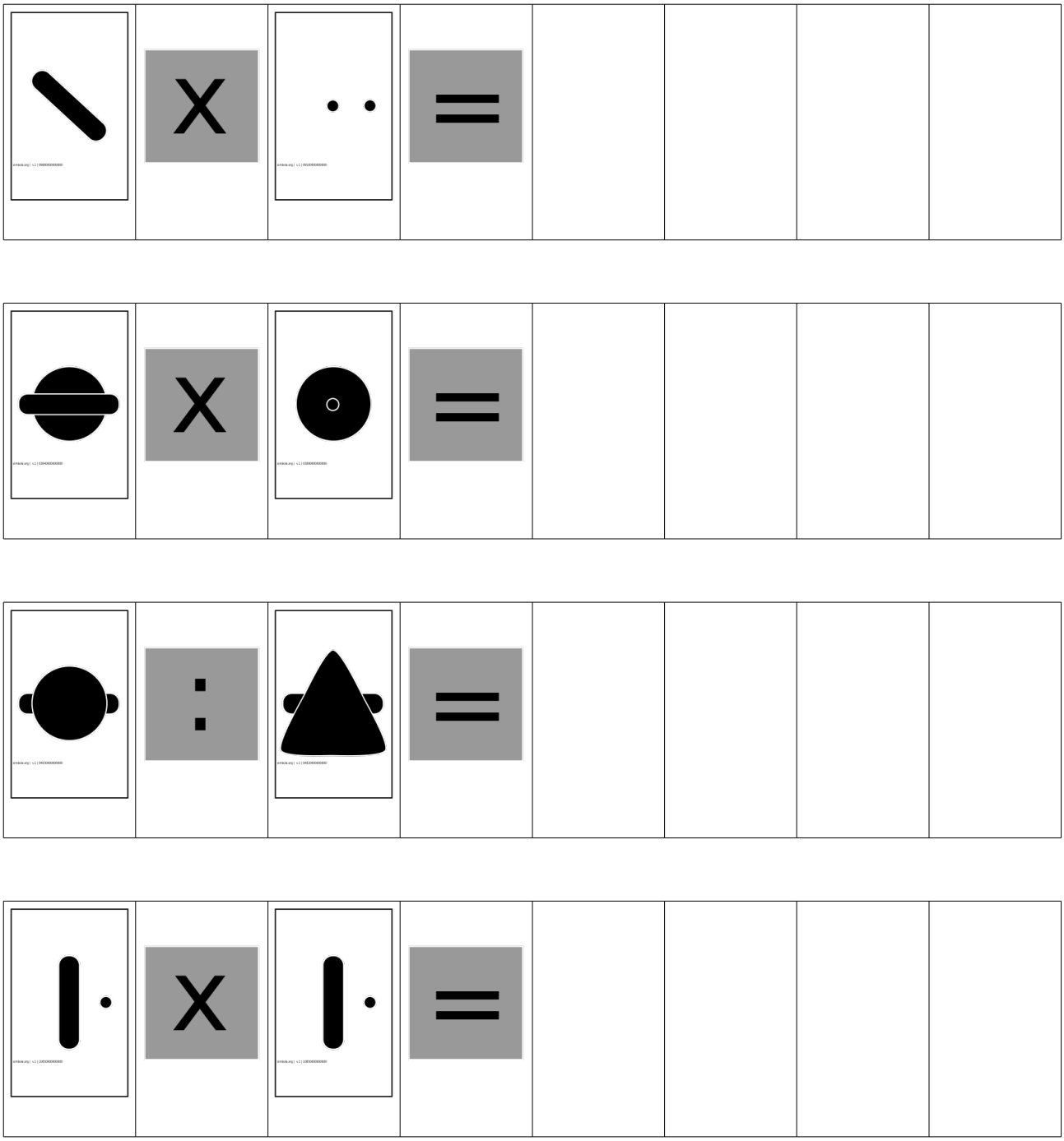

# Exercises I.

www.simbola.org

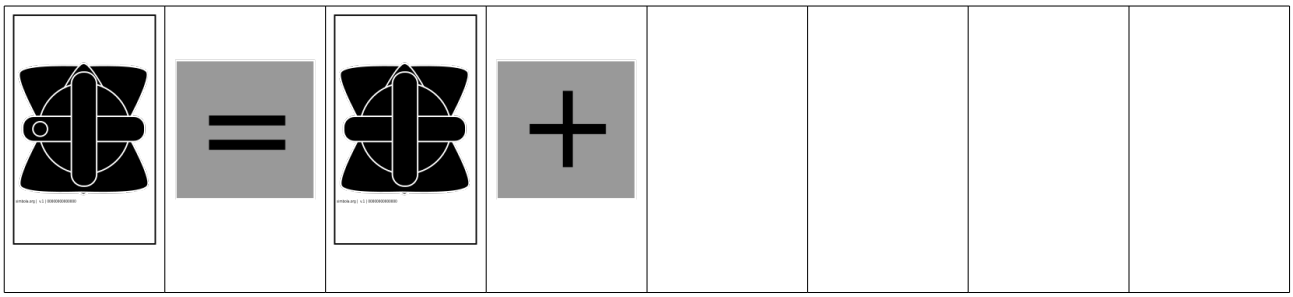

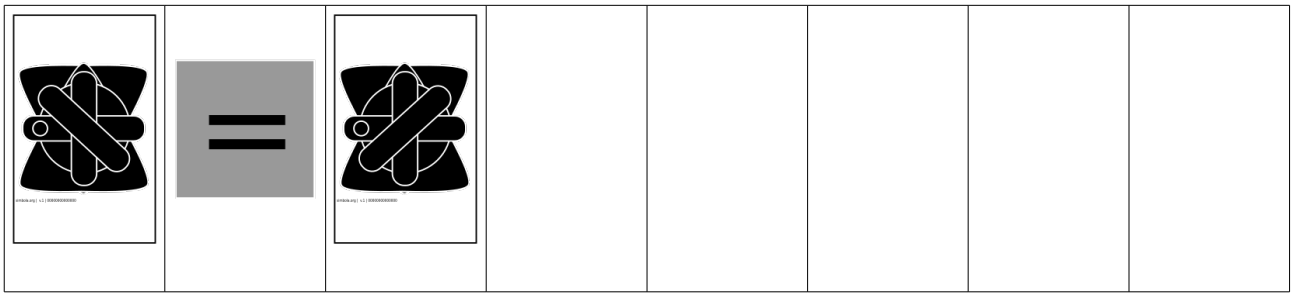

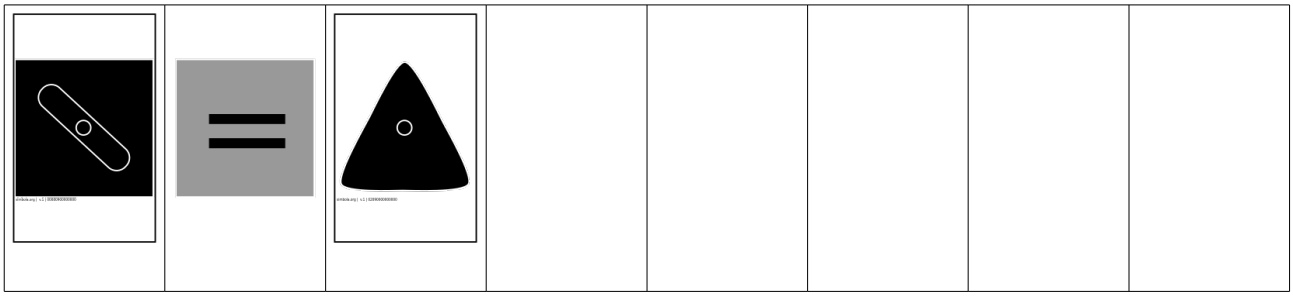

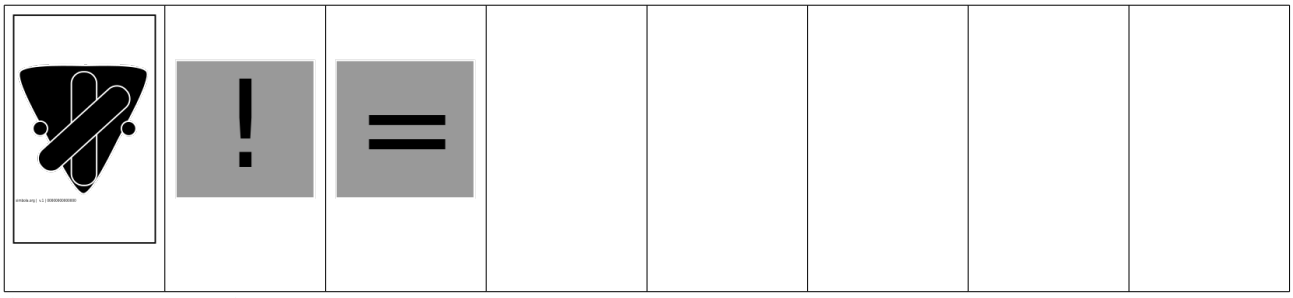

In the following exercise add the missing operator:

(! means faculty)